SYMMETRY 1

This exercise will prepare you for this topic.

Answer all the questions.

1.

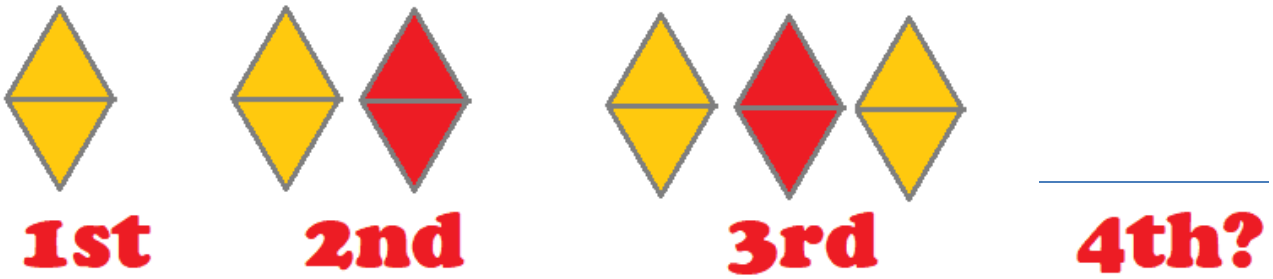

Which of the following is the fourth element for pattern below?

2.

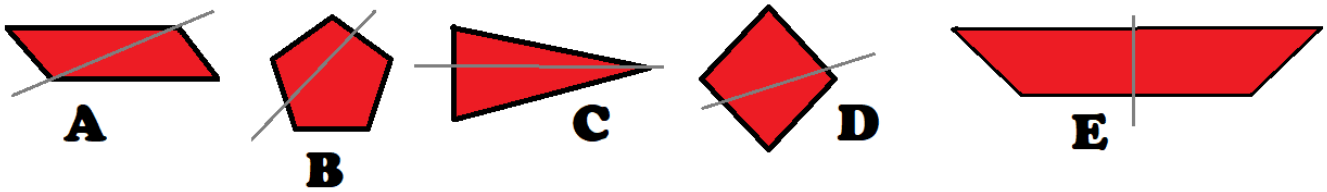

Select the shape that show a line drawn to divide the shape into equal halves.

3.

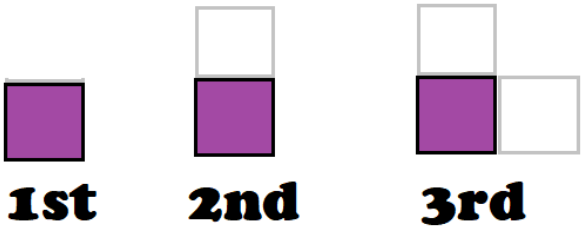

Select the fifth shape.

Choice:

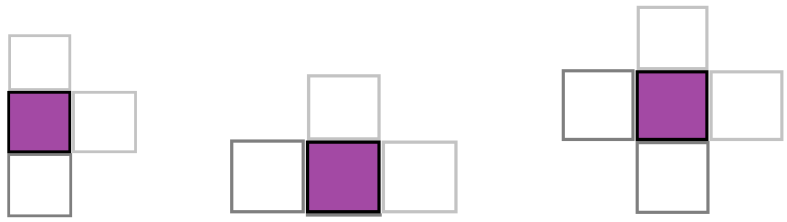

Match the following plane shapes and their name.

SORT ELEMENTS

- circle
- square
- triangle
- rectangle
- pentagon
- hexagon

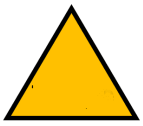	
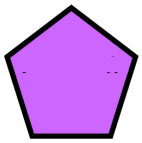	
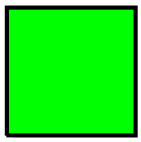	
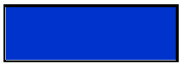	
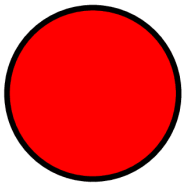	
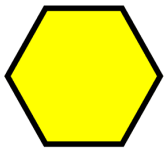	