Name: _____ Date_ _____

CLASSIFYING ANIMALS

Animals can be classed. Think of how animals are classed and answer the following questions.

1. QUESTION

Write the name of each animal below. Then write the class each of the vertebrates below belongs to.

Animal	Name and Class
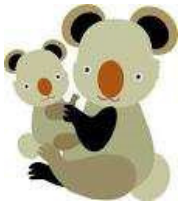	
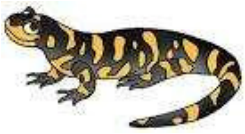	
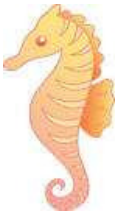	
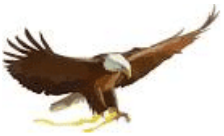	
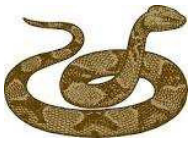	

Name: _____ Date_ _____

2.

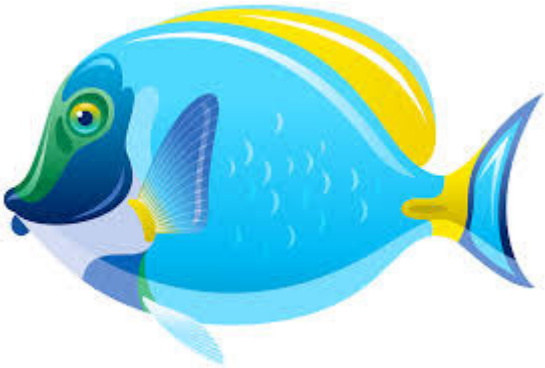

QUESTION

Animals with backbones are called ___.

- anthropoids
- vertebrates
- invertebrates
- crustaceans

3. QUESTION

Which of the following are invertebrates?

- fish
- arachnids
- insects
- reptiles

4.

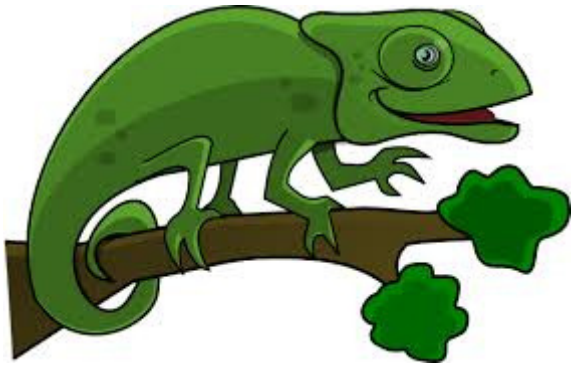

QUESTION

Phylum cordata refers to animals that _____.

- have no backbone.
- have a backbone.
- have a hard shell.

5. QUESTION

These two belong to the phylum antropoda class of animals.

- amphibians
- arachnids
- insects
- reptiles

Name: _____ Date_ _____

6.

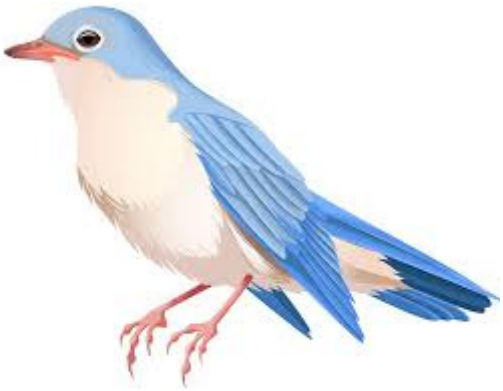

QUESTION

These animals: seal, dog, cat, kangaroo have one thing in common. What is it?

- They sleep long.
- They take the same time to learn to walk.
- They drink milk when they are young.
- They eat the same foods.

7. QUESTION

What makes an animal a bird?

- wings
- beak
- feathers
- fur
- hatch from eggs

8. QUESTION

Which of the following does not make the animal a fish?

- breathe air
- live in water
- have gills
- have scaly skin.

9. QUESTION

An archerfish can do one of the following. It can ____.

- crawl on land
- smell the presence of insects with its elephant-like nose
- shoot down passing bugs with a stream of water
- live on both land and in water

Name: _____ Date_ _____

10. QUESTION

An animal that has a scaly skin, is cold-blooded, and is always born on land belongs to the class of ____.

- mammals
- reptiles
- amphibians
- fish

11.

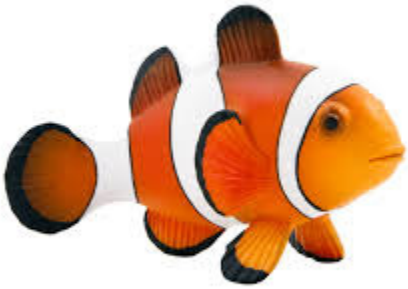

QUESTION

Which of the following does not describe the class of amphibians?

- born in water
- breathes with gills.
- have a hard covering over its whole body
- live on land when it grows up

12.

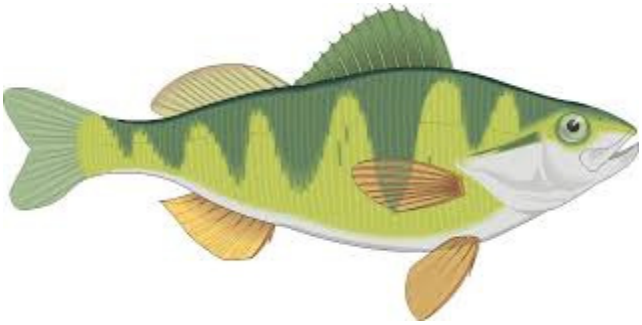

QUESTION

Which is not an example of a mammal?

- a human being
- a whale
- a green sea turtle
- a zebra

13. QUESTION

Which of the following is not a fish?

- a clownfish
- an eel
- a perch
- a whale

Name: _____ Date_ _____

14. QUESTION

You found some hard-shelled eggs lying on the ground. A little scaly skinned creature hatched out of them. What kind of animal would they be?

- amphibian
- reptile
- mammal
- anthropod

15. QUESTION

This class of animal can grow back its tail if it was cut off.

- fish
- amphibians
- birds
- reptiles

16.

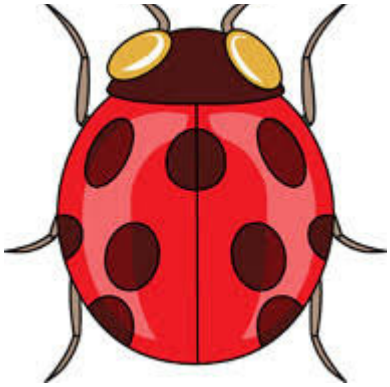

QUESTION

The term used to describe many-legged creatures are called ____.

- bipods
- arthropods
- millipods
- arachnids

17. QUESTION

_____ lay eggs that are soft and have no shells.

- amphibians
- reptiles
- birds
- mammals

Name: _____ Date_ _____

18. QUESTION

This type of animals traps animals in webs made of silk.

- bees
- arachnids
- spiders
- crustacean

19.

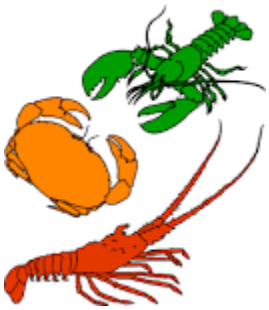

QUESTION

The following creatures are called _____.

- arachnids
- crustaceans
- insects
- vertebrates

20. QUESTION

Which of the following is NOT a way for insects to protect themselves?

- painful stings
- pretending to be something else
- smell bad
- taste bad
- squirts water from its mouth

Name: _____ Date_ _____

21. QUESTION

A tadpole is a young frog. Before the tadpole becomes an adult, it will have to ___.

- learn how to swim
- go through a metamorphosis
- lay eggs
- hibernate

22. QUESTION

I have dry, scaly skin, I live in the desert. My eggs have hard shells, and my babies look just like me. I am….

- a mammal
- an amphibian
- a reptile
- not enough information

23. QUESTION

Both amphibians and reptiles are cold-blooded. This means….

- their blood is cold.
- they can't make their own body heat.
- they make their own body heat.

24. QUESTION

How is the skin of the amphibian different from that of reptiles?

- Their skin is rough and dry.
- Their skin needs to stay moist.
- Their skin cannot dry out easily.

Name: _____ Date_ _____

25. QUESTION

Determine if the following characteristics belong to a reptile or an amphibian.

Tick the block if it is "yes" or place an x if it is a "no" for each characteristic.

This animal…	AMPHIBIANS	REPTILES
…must lay its eggs in water.	☐	☐
…gets it heat from the air, water, or ground around them.	☐	☐
… is covered in scales that helps keep moisture in.	☐	☐
… has a jelly-like coating that can dry out easily.	☐	☐
… looks much like its parents when young.	☐	☐
… is tied to the water.	☐	☐
…has claws that is used for digging.	☐	☐

Name: _____ Date_ _____

OBSERVABLE CHARACTERISTICS 1

Exercises

1. Which one of the following animals is covered with feathers? Circle your answer.

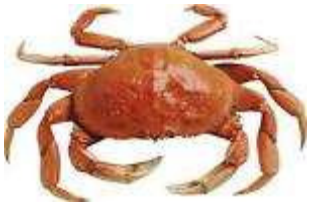

A

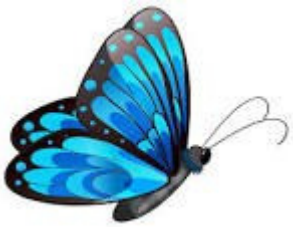

B

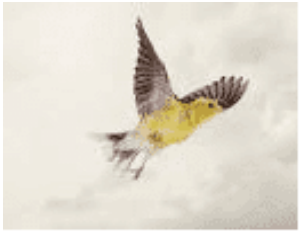

C

2. Which one of the following animals is covered with scales? Circle your answer.

A

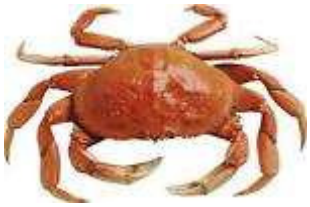

B

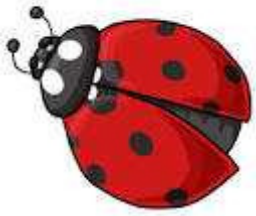

C

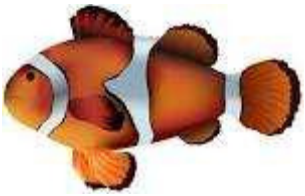

3. Which one of the following animals is covered with fur?

A

B

C

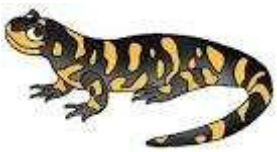

Name: _____ Date_ _____

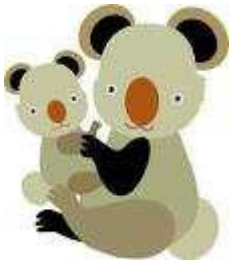

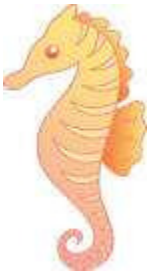

4. Which one of the following animals is covered with a shell?

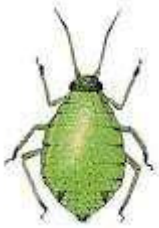

A

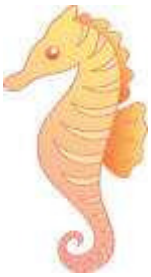

B

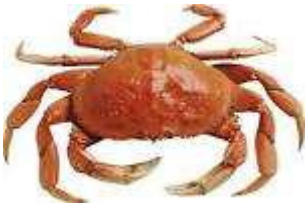

C

5. Which one of the following animals moves by crawling?

A

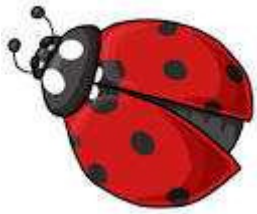

B

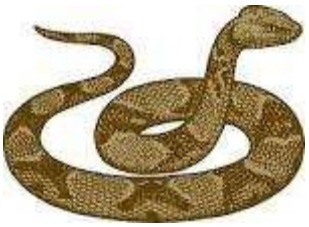

C

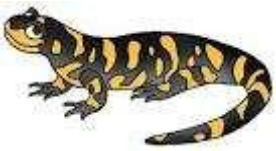

Name: _____ Date_ _____

6. Which one of the following animals moves by jumping?

A

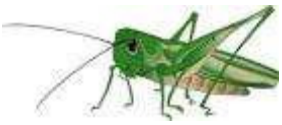

B

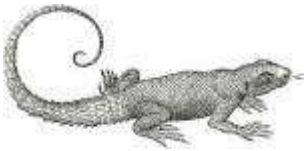

C

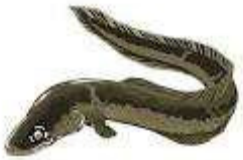

7. Which one of the following animals moves by flying?

A

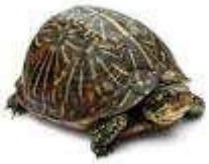

B

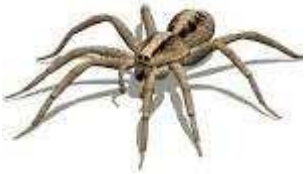

C

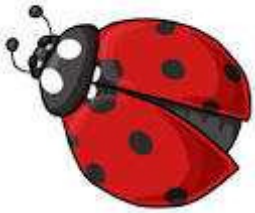

8. Which one of the following animals moves by swimming?

A

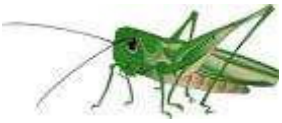

B

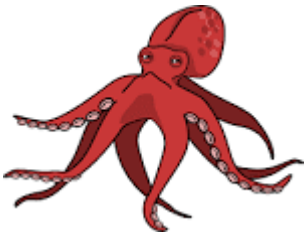

C

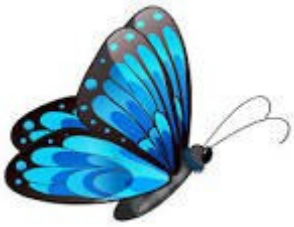

Name: _____ Date_ _____

9. Which one of the following animals moves fast?

A

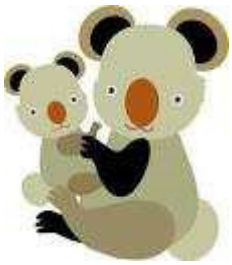

B

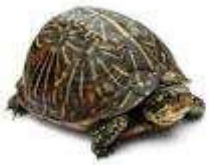

C

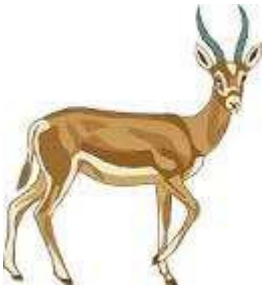

10. Sort the following animals below according to its observable characteristic. Type your answer in alphabetical order.

Cow

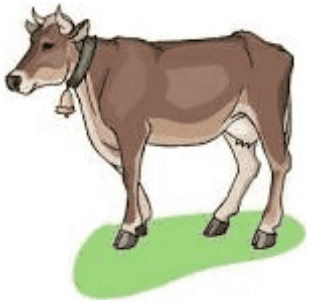

butterfly

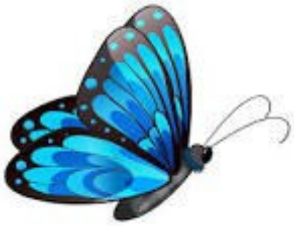

jellyfish

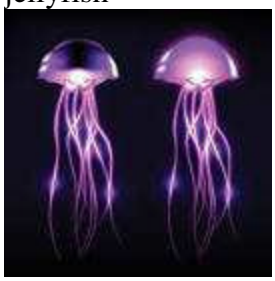

octopus

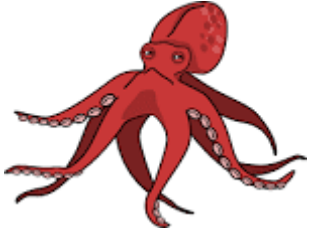

pig

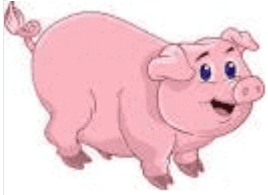

horse

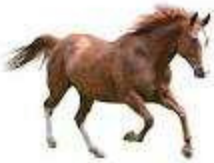

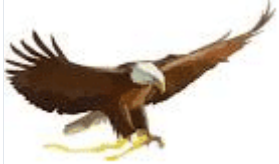

crab

eagle

turtle

Name: _____ Date_ _____

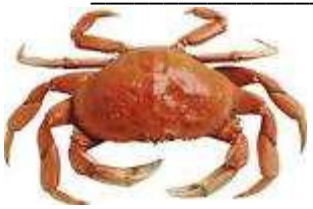

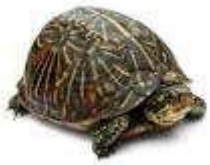

gazelle

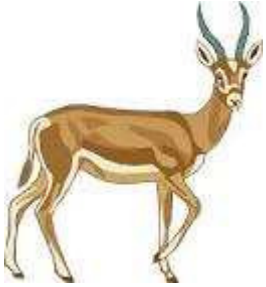

ladybug

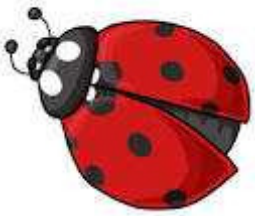

parrot

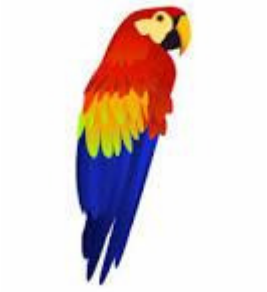

Sort the animals above according to the following:

a. Animals with tentacles

b. Animals with horns

c. Animals with wings

d. Animals with hard shells

e. Animals with hooves

f. Animals with claws

g. Animals that are insects