Name: _____ Date_ _____

OBSERVABLE CHARACTERISTICS 2

Classify the following animals according to their observable characteristics.

Name the following animals. Then circle the animals that have two (2) limbs.

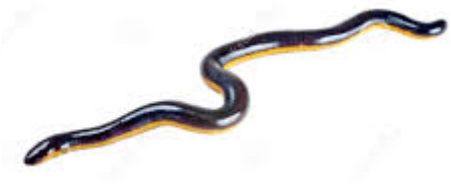
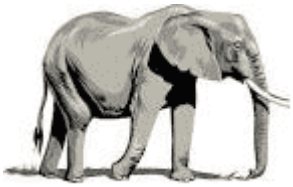
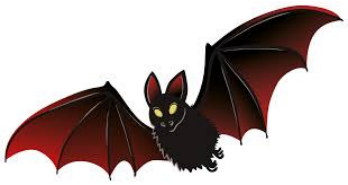
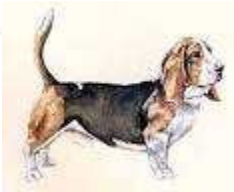

_____ _____ _____ _____

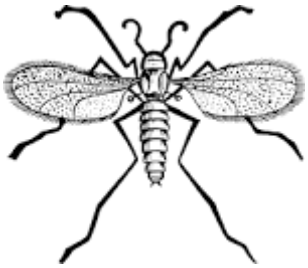
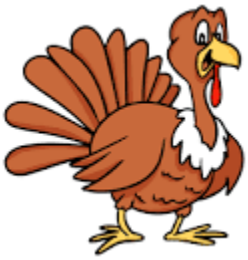
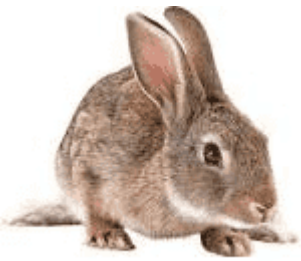
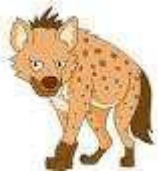
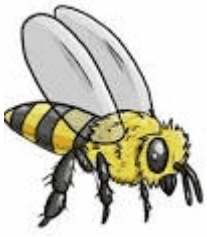

_____ _____ _____ _____ _____

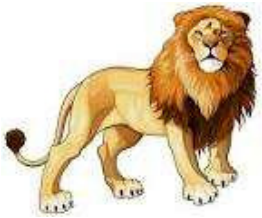
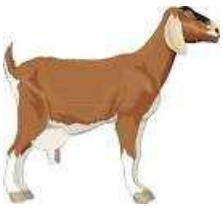
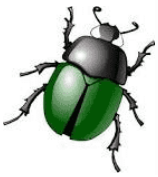
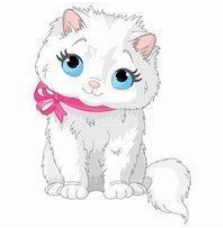
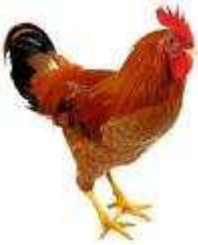
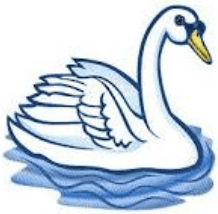

_____ _____ _____ _____ _____ _____

Name: _____ Date_ _____

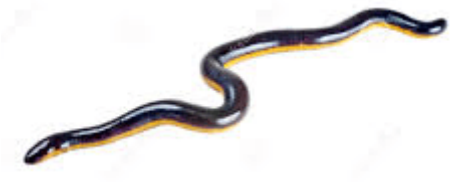

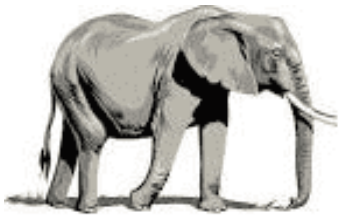

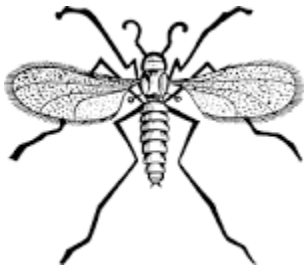

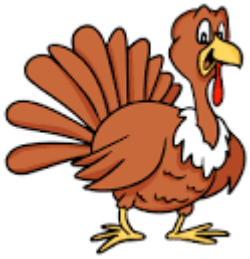

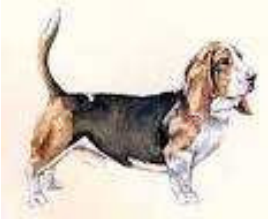

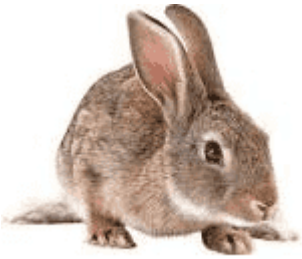

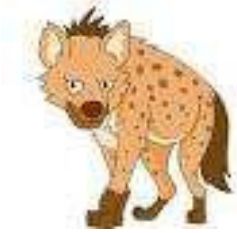

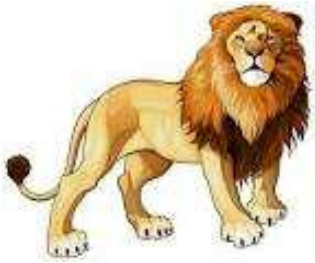

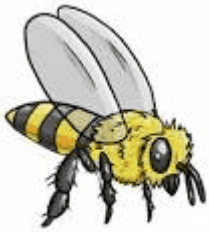

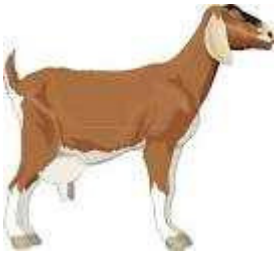

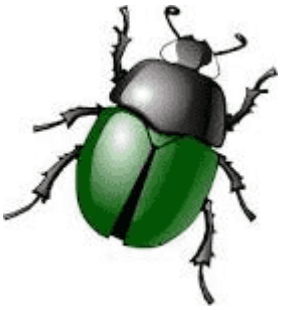

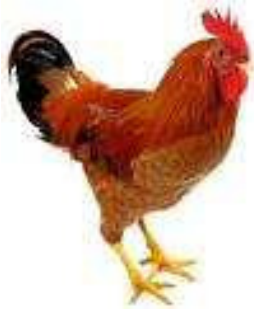

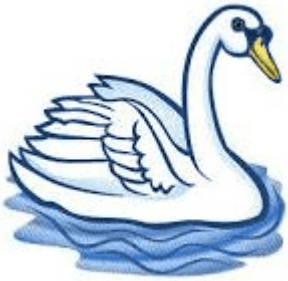

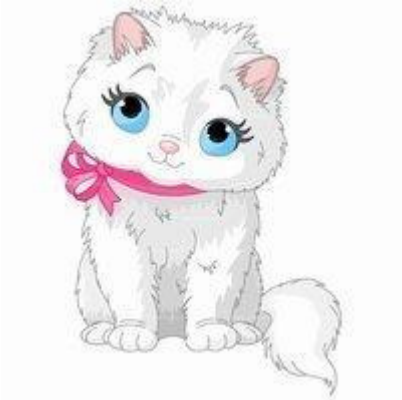

Classify the following animals according to their observable characteristics. Use the table below.

Name: _____ Date_ _____

Arrange the pictures according to their class.

Animals with six legs.	Animals with 4 limbs.	Animals with 2 legs	Animals with wings.