Name: _____ Date: _____

Mental Math Worksheet

Read each question carefully.

1. Statistics

Each fruit represent a number as shown.

Apple 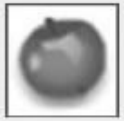 = 2

Banana 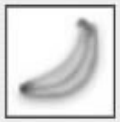 =3

Grape 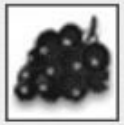 =4

Orange 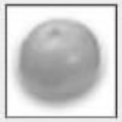 =5

Calculate the amount each group represents.

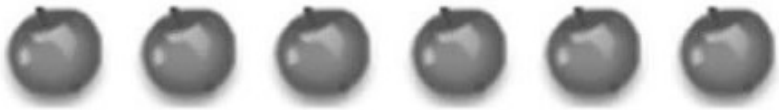 =

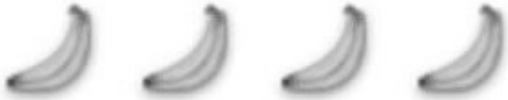 =

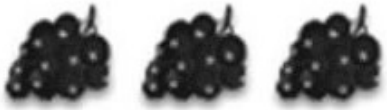 =

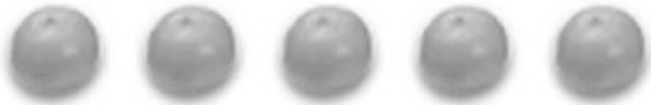 =

2. Count in 10s

Name: _____ Date: _____

Mental Math Worksheet

3.

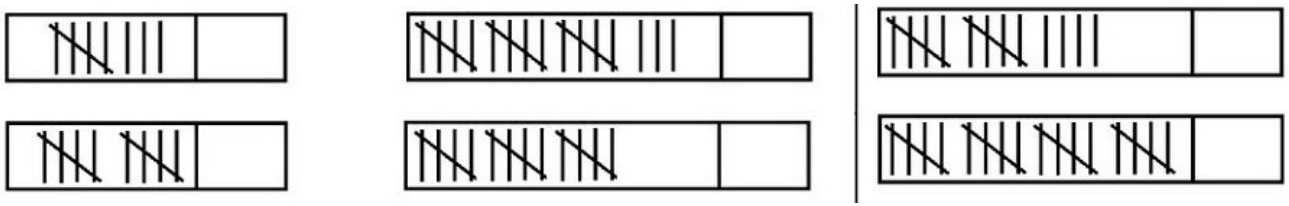

Write the amount.

4. Write the amount for each animal.

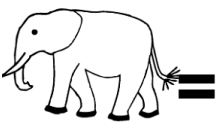 =	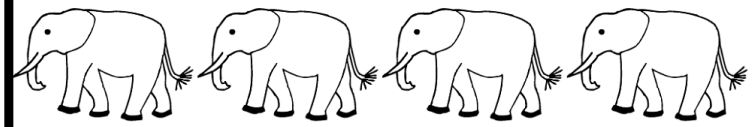	𝍸𝍸𝍸𝍸
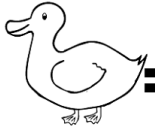 =	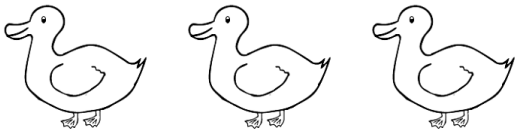	𝍸 I
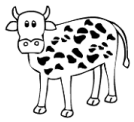 =	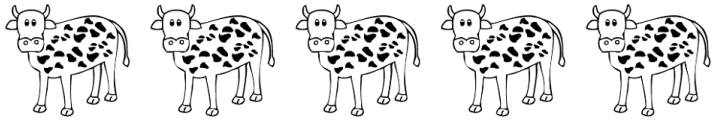	𝍸𝍸 II
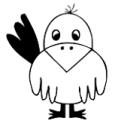 =	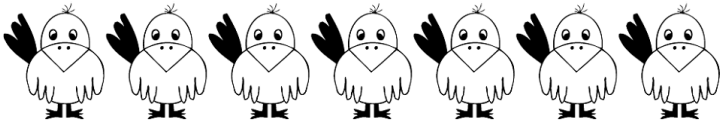	𝍸𝍸𝍸𝍸𝍸𝍸𝍸

Name: _____ Date: _____

Mental Math Worksheet

5.

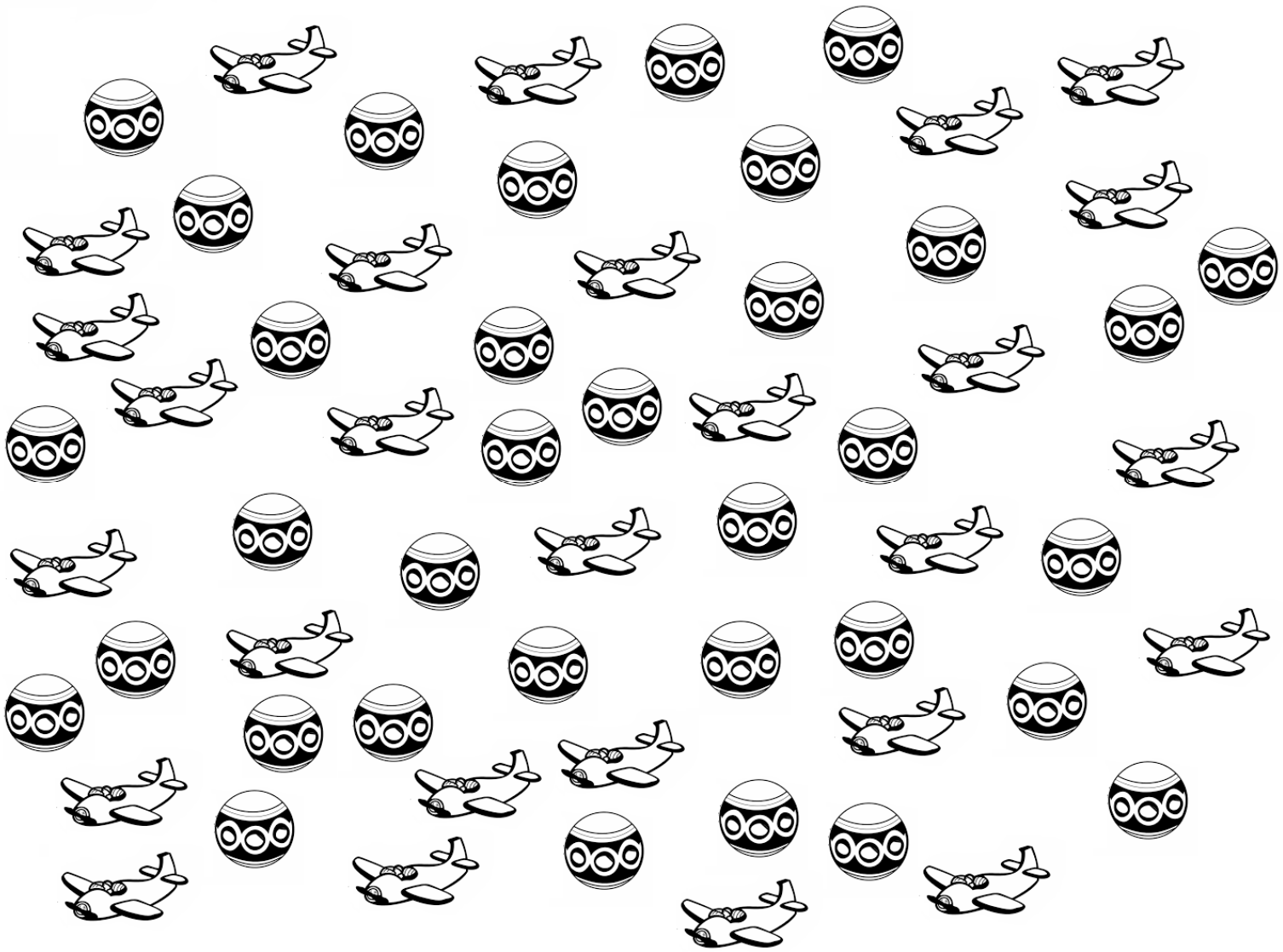

Count and tally.

Name: _____ Date: _____

Mental Math Worksheet

	Tally	Amount
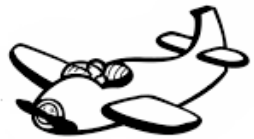		
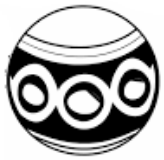		

6. Complete the following statement concerning question 5.

   a.

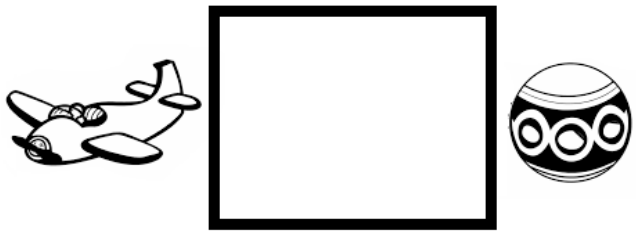

Write <, >, = in the space provided.

   b. By how much is one more than the other?